# Fraction squares

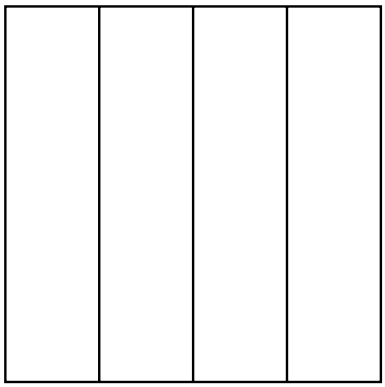

This square is divided into quarters.

How else can you divide a square into quarters?

And how else?

$\frac{4}{4}$

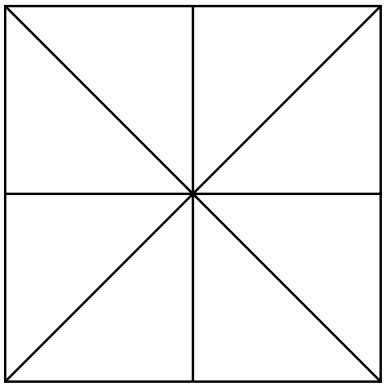

This square is divided into eighths.

How else can you divide a square into eighths?

And how else?

$\frac{8}{8}$

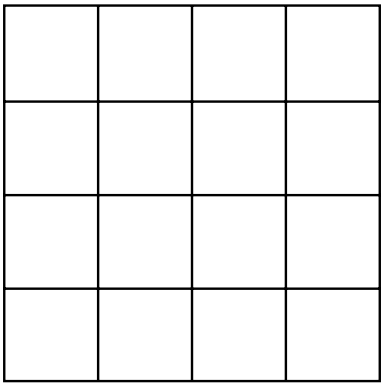

This square is divided into sixteenths.

How else can you divide a square into sixteenths?

And how else?

$\frac{16}{16}$



© BEAM Education www.beam.co.uk