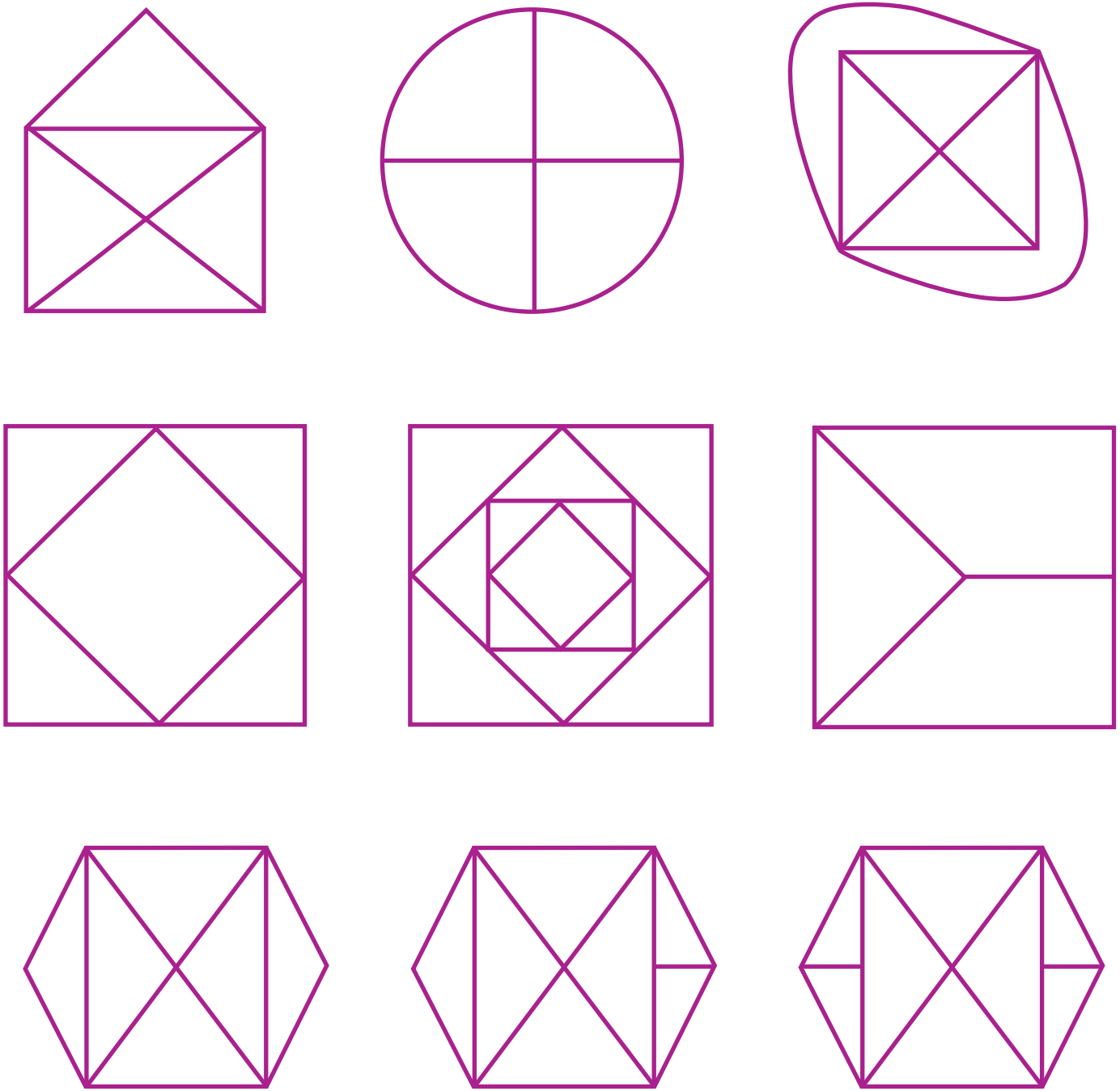

Five of these networks can be traced without taking your pencil off the page.

Which ones?

Find a rule which predicts which networks are traceable.

Test your rule with some networks of your own.

Getting there